2007 New York State Science Olympiad – Basic Weather **Station 5**

5-1 What atmospheric phenomenon is shown in Figure 5A on page 3?

5-2 What type of cloud was probably present in the sky at the time of the photograph in Figure 5A on page 3?

5-3 What type of cloud produced the atmospheric phenomenon in Figure 5B on page 3?

5-4 What is the name of the atmospheric phenomenon shown in Figure 5C on page 4?

5-5 In Figure 5D on page 5, a surface weather map for April 12, 2007, what is the air temperature at the station at the center of the high pressure system located in eastern Kansas?

5-6 In Figure 5D on page 5, a surface weather map for April 12, 2007, what is the air pressure at the station at the center of the high pressure system located in eastern Kansas?

5-7 Is precipitation falling at any of the stations plotted in Figure 5D on page 5?

5-8 Figure 5E on page 6 is a water vapor satellite image taken on April 12, 2007. What does the black stripe from New York City through New York State indicate:

A. Snow on the ground

B. High clouds

C. Very moist, high water vapor content of the atmosphere

D Dry, extremely low water vapor content of the atmosphere

5-9 What type of front lies just off the mid-Atlantic coast (New Jersey, Delaware and Maryland) based on Figure 5E on page 6?

5-10 Figure 5F on page 7 is a visible satellite picture of a tropical cyclone in the southern hemisphere off the coast of Madagascar. Viewed from the satellite, the circulation around this cyclone is:

A. Clockwise B. Counterclockwise C. Variable

5-11 Based on the three cell model of the general circulation of the atmosphere, the cyclone should move towards the_____

A. North B. East C. South D. West

Photographs reprinted with permission from Mike Hollingshead

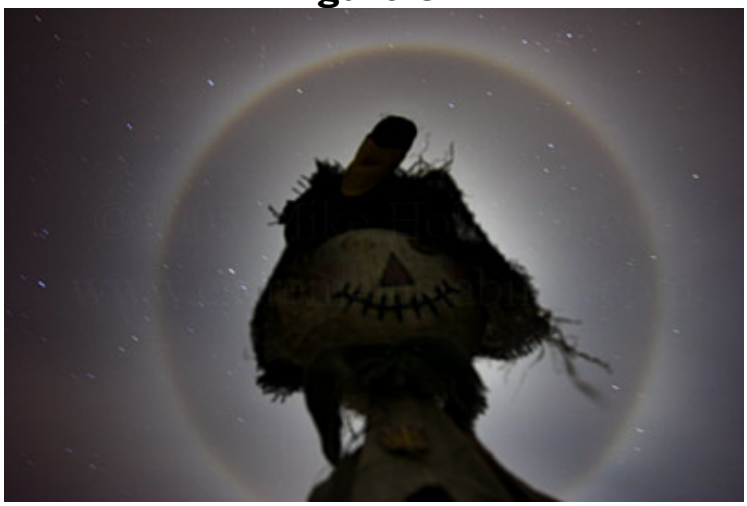

Figure 5A

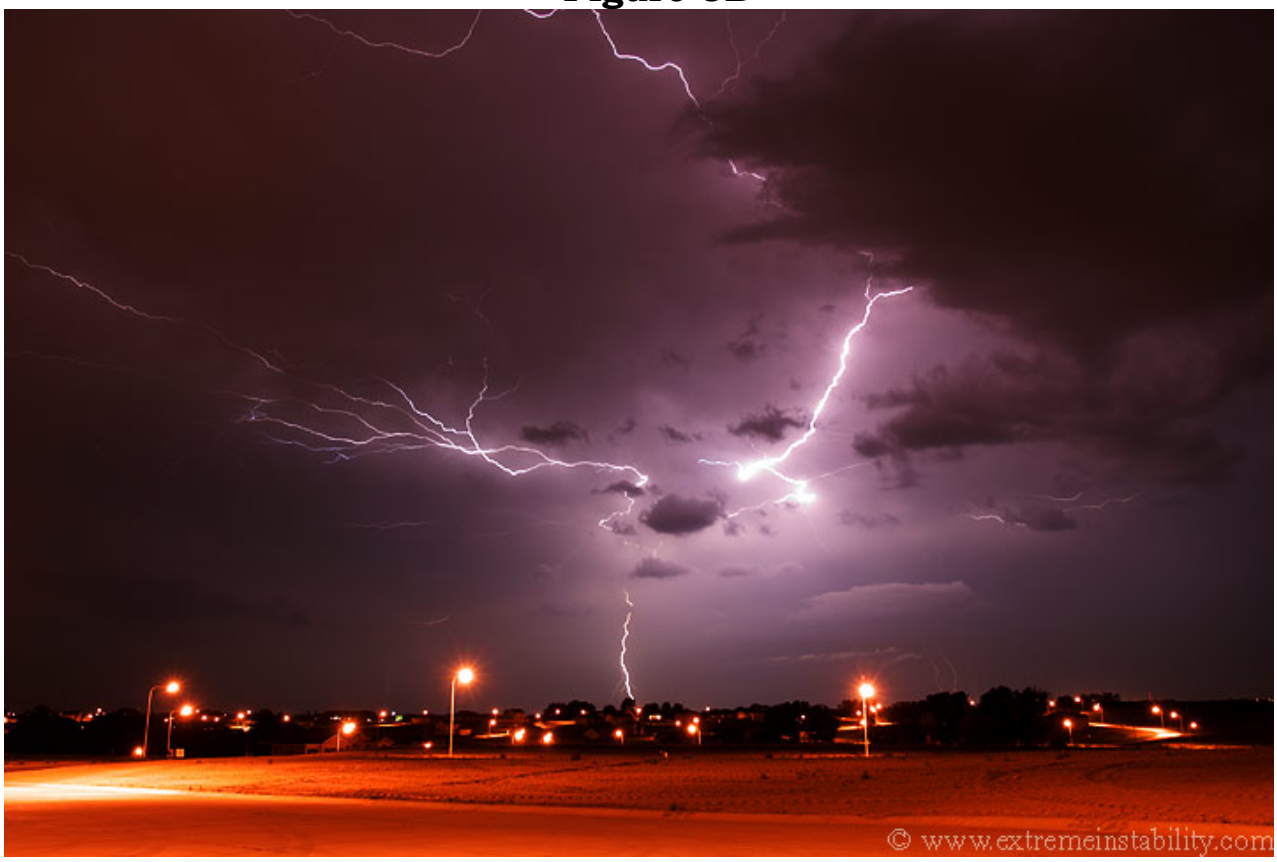

Figure 5B

Figure 5 C

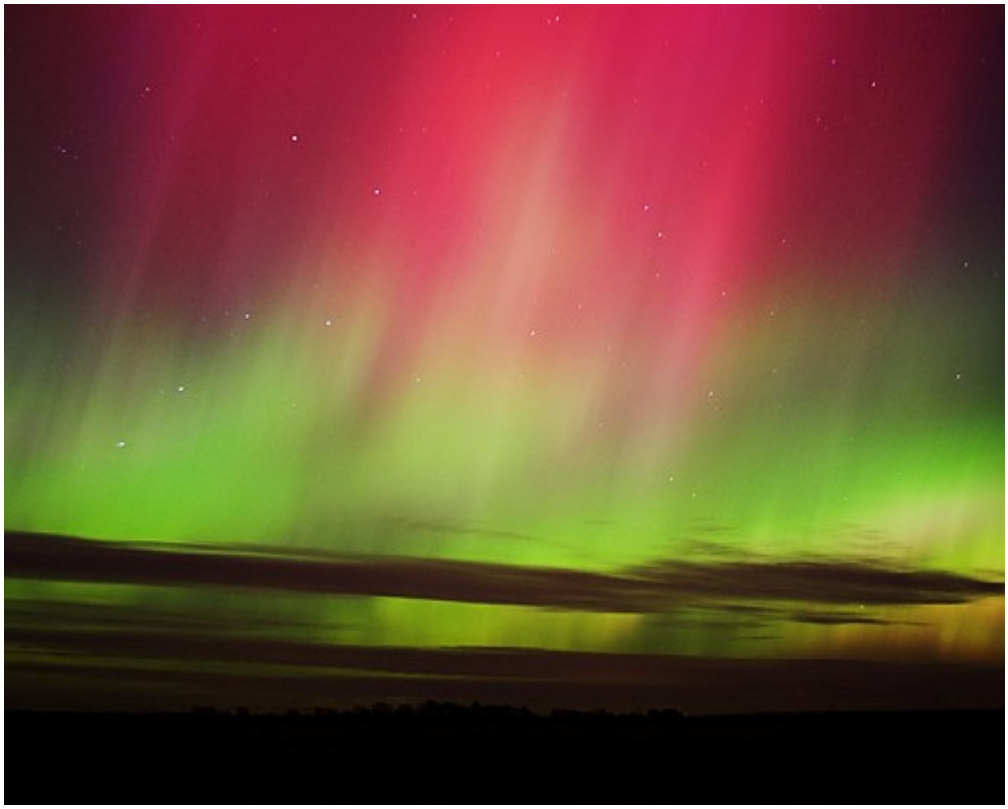

Sample Station Plot

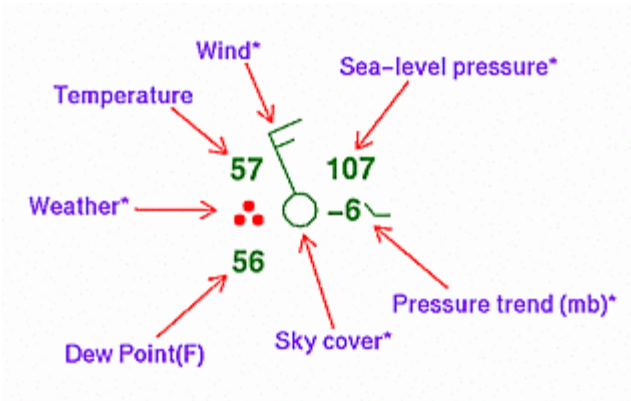

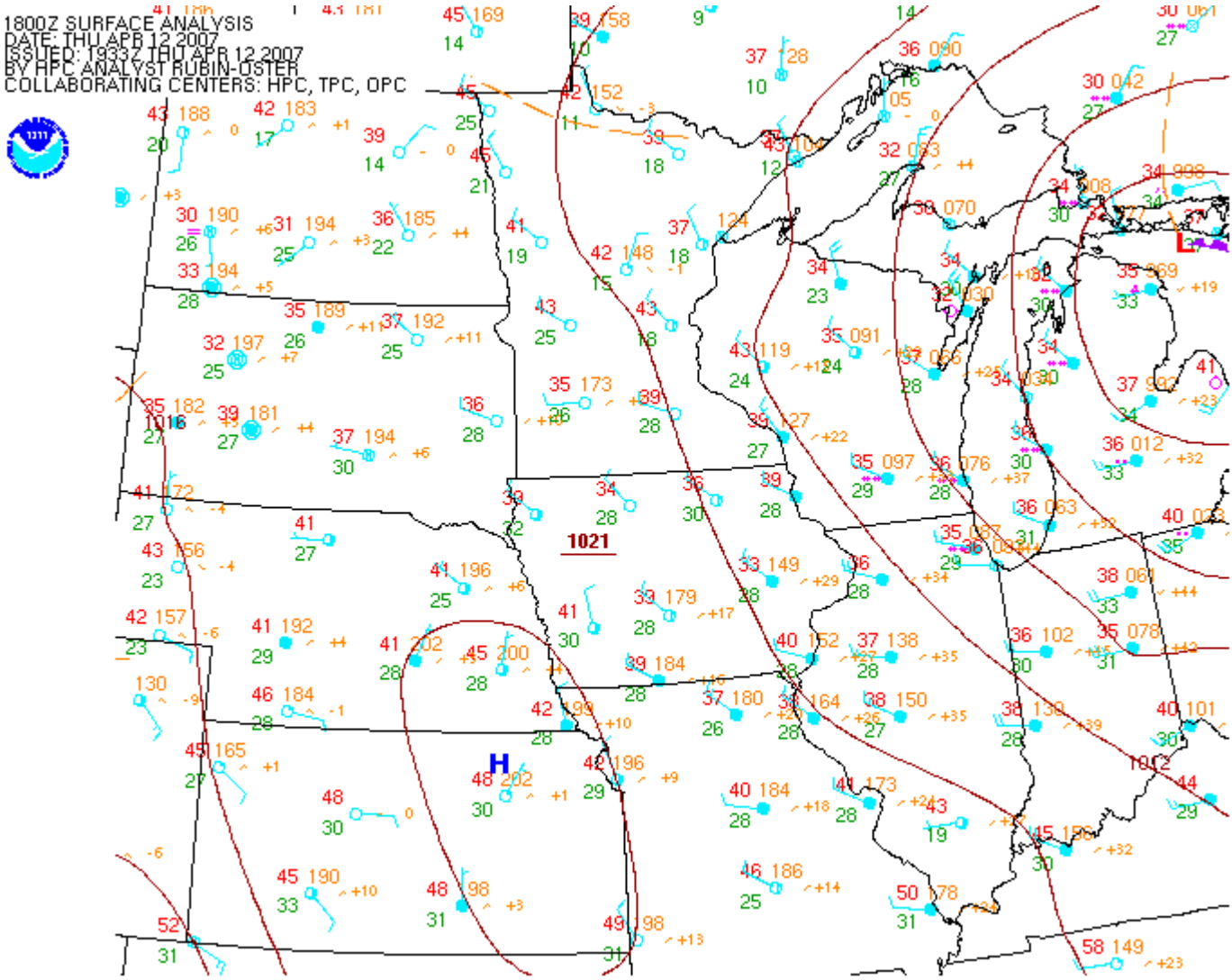

Figure 5D

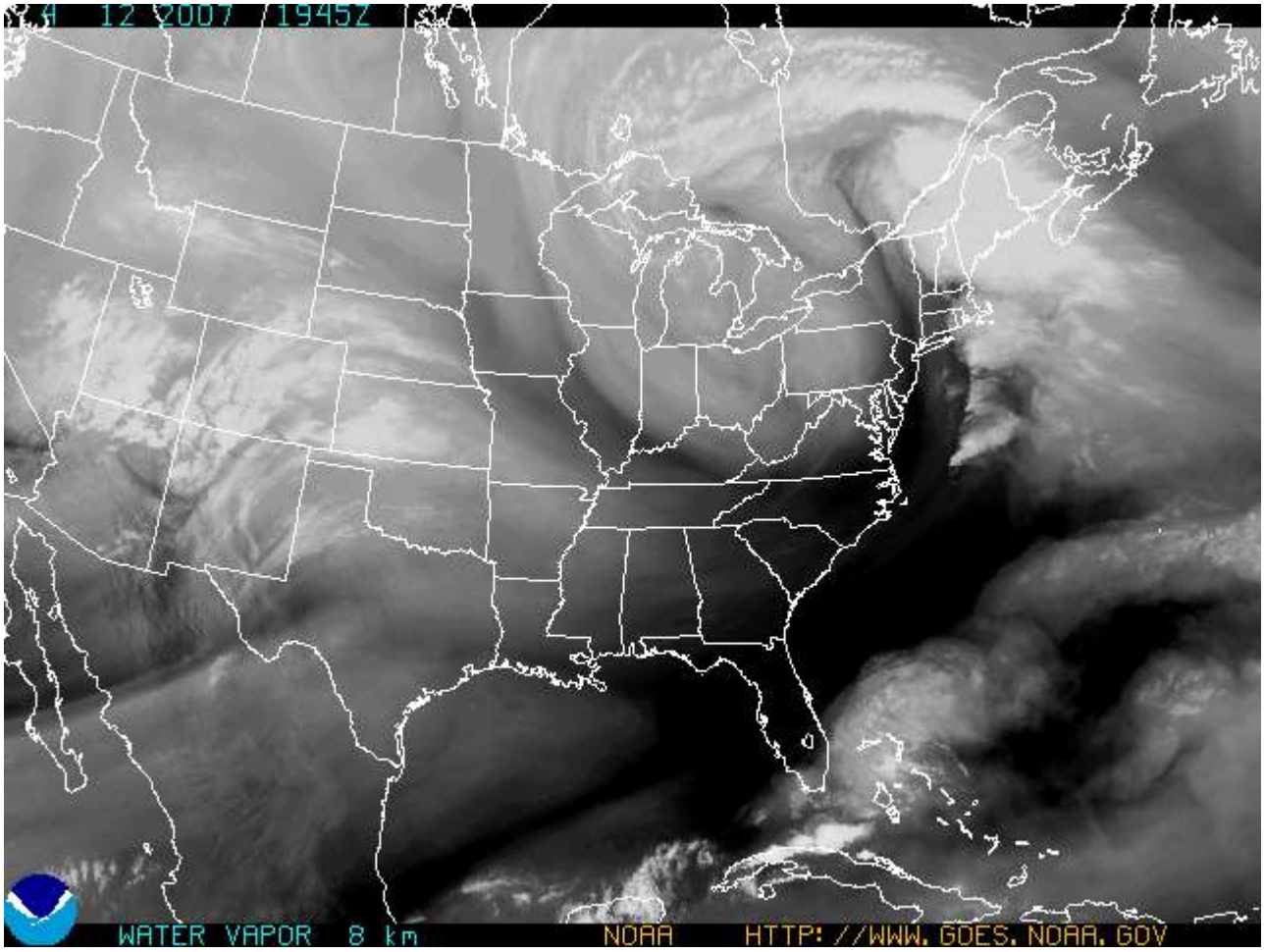

Figure 5E

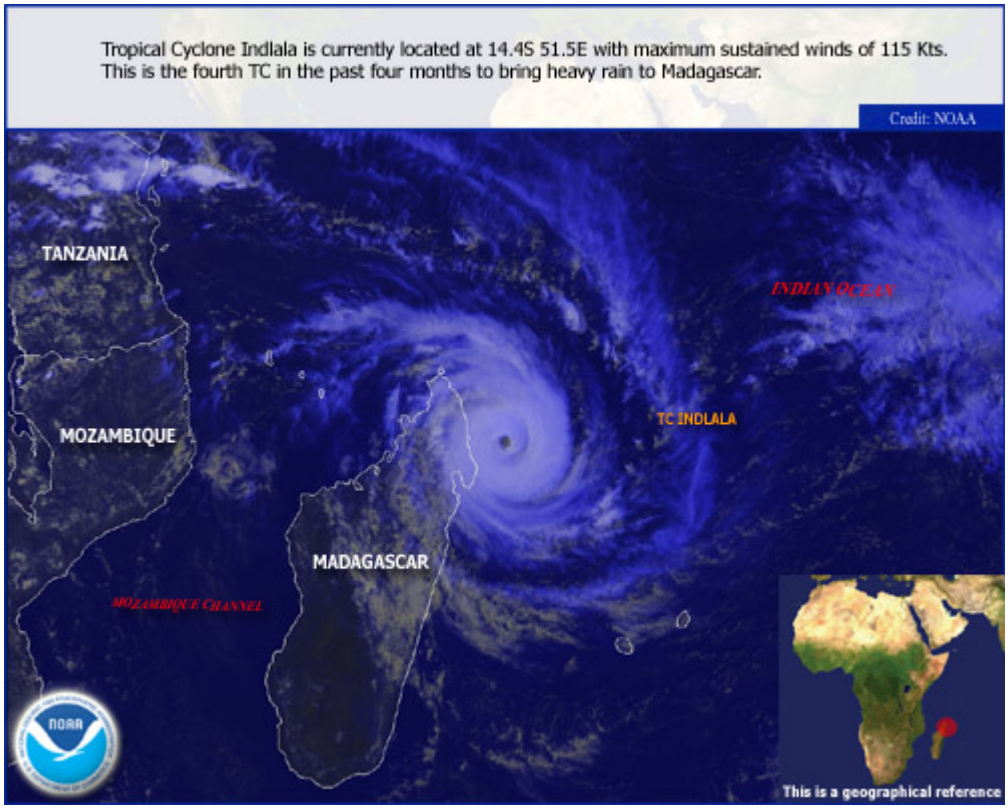

Figure 5F

1800Z SURFACE ANALYSIS
DATE: THU APR 12 2007
ISSUED: 1933Z THU APR 12 2007
BY HPC ANALYST RUBIN-OSTER
COLLABORATING CENTERS: HPC, TPC, OPC
1021
H
L

Tropical Cyclone Indlala is currently located at 14.4S 51.5E with maximum sustained winds of 115 Kts.
This is the fourth TC in the past four months to bring heavy rain to Madagascar.
Credit: NOAA
TANZANIA
MOZAMBIQUE
MADAGASCAR
MOZAMBIQUE CHANNEL
INDIAN OCEAN
TC INDLALA
This is a geographical reference